Name: _____ Primary 5-a-day Bronze

28th October

$$\begin{array}{r} 6\ 2 \\ -\ 4\ 6 \\ \hline \end{array}$$

23×4

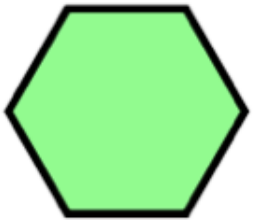

Name this shape

Bread	
Soup	£1.30
Milk	£0.95
Total	£3.50

How much was the bread?

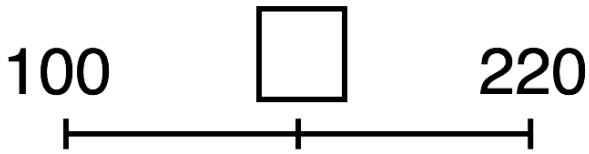

Which number comes halfway between 100 and 220?

© Corbettmaths 2017