Name: _____ Primary 5-a-day Bronze

30th October

$701 - 5$

$\frac{1}{4}$ of 48

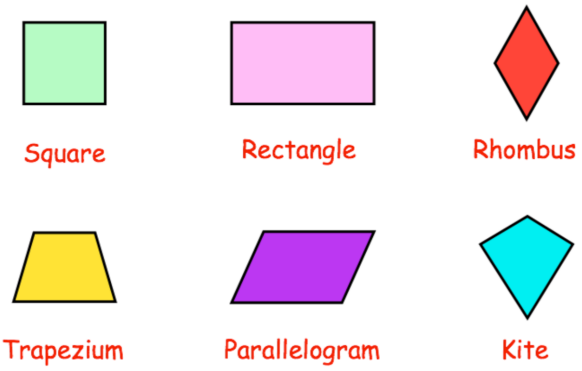

Which shape has no parallel sides?

James wants to shade $\frac{5}{8}$ of this shape

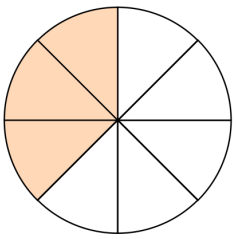

Complete the shading.

Chloe wants to buy 3 suitcases.

Two suitcases cost £26 each and the other suitcase costs £15.

What is the total cost of the three suitcases?

© Corbettmaths 2017