Name: _____ Primary 5-a-day Bronze

3rd May

8×3

$\frac{1}{3}$ of $\square = 4$

Below is an addition pyramid.

To find the number in a block, add the two blocks below it

	30	
20		10

Find the missing numbers in this addition pyramid

45	38	15

A tray holds 20 flasks.
A school has 8 trays of flasks

How many flasks are there in total?

Here are some number cards

2 4

1 3 5

Use each card once to make the subtraction correct

$$\begin{array}{r} \square\,\square\,\square \\ -\ \square\,\square \\ \hline 7\ 8 \end{array}$$

© Corbettmaths 2017