Name: _____ Primary 5-a-day Bronze

29th April

$455 + 30$

6×6

Nine hundred and twenty people visited a museum.

Write **nine hundred and twenty** in figures

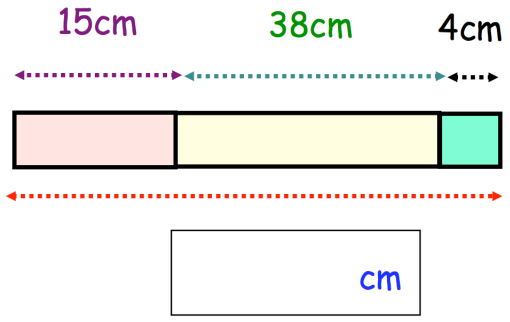

Michael put a pink block, yellow block and blue block beside each other

Work out the total length

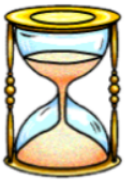

How many seconds are in 4 minutes?

© Corbettmaths 2017