Name: _____ Primary 5-a-day Bronze

28th April

7×7

$105 - 60$

How many faces does a triangular prism have?

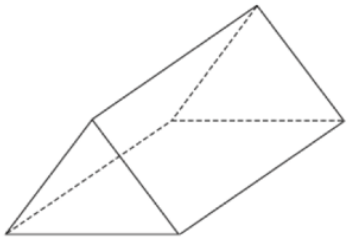

Show the time 3:45 on the clock

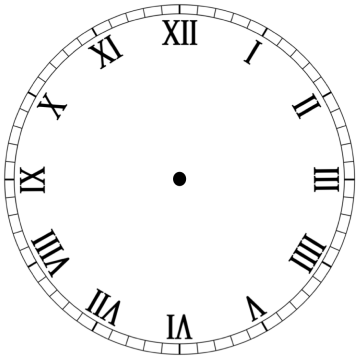

Jenna has £30
Kelly has £7 more than Jenna

How much money do they have in total?

© Corbettmaths 2017