Name: _____ Primary 5-a-day Bronze

23rd April

$54 - 26$

$\frac{1}{3}$ of 90

There are 46 children in an assembly hall.

Half of the children **leave** the assembly hall and 56 more children **enter** the assembly hall.

How many children are in the assembly hall **now**?

Arrange these amounts in order, starting with the **smallest** amount

£0.85 £10

£6.20 91p £1.77

smallest largest

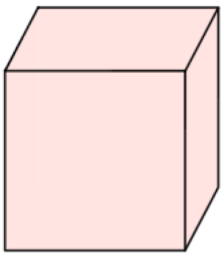

How many vertices does a cube have?

© Corbettmaths 2017